Name_____ Date_____

Measurement
Unit 2 Line Master 2

Start and End Times

Start Time	End Time
Time: _____ 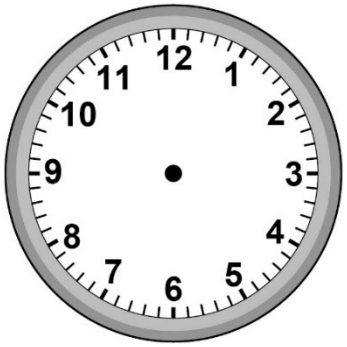	Time: _____ 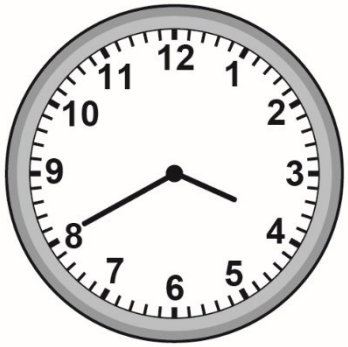
Duration: $\frac{1}{2}$ h or _____ min	
Time: _____ 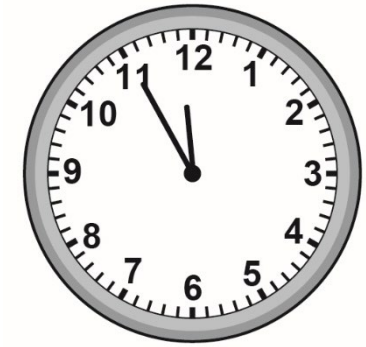	Time: _____ 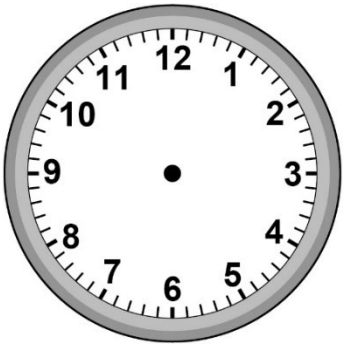
Duration: $\frac{2}{3}$ h or _____ min	
Time: _____ 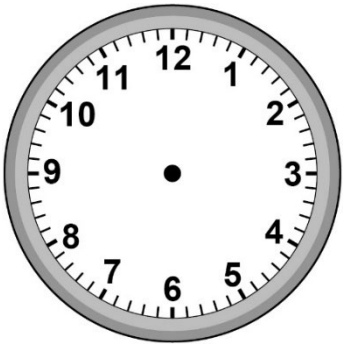	Time: _____ 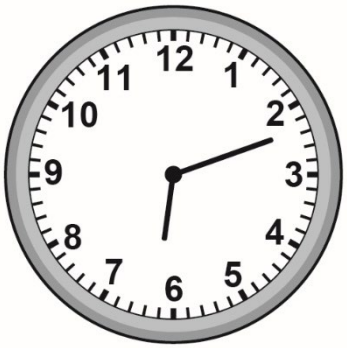
Duration: $\frac{3}{4}$ h or _____ min	

Copyright © 2024 Pearson Canada Inc.
The right to reproduce or modify this page is restricted to purchasing schools.
This page may have been modified from its original.