Name_____ Date_____

Geometry
Unit 1 Line Master 2a

What's My Measure?

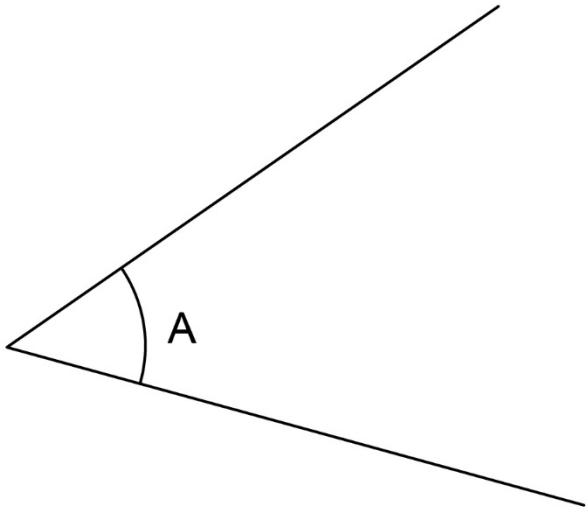

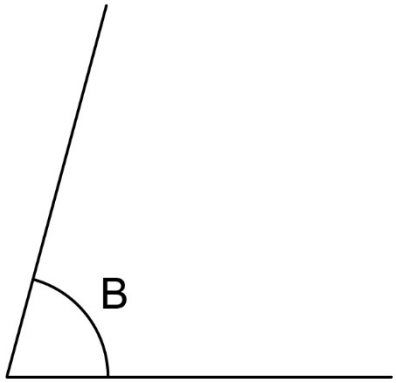

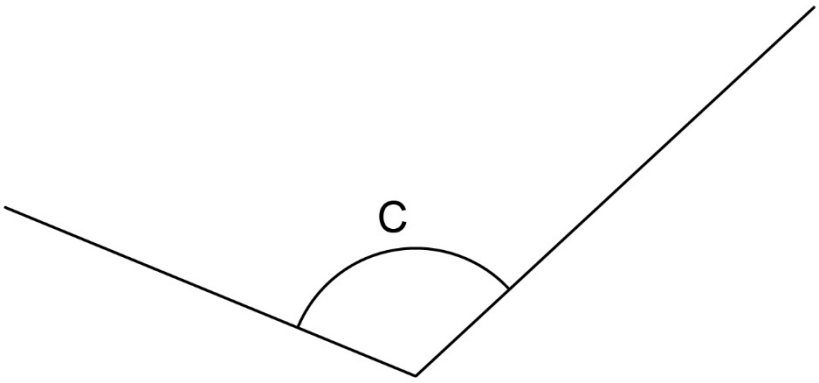

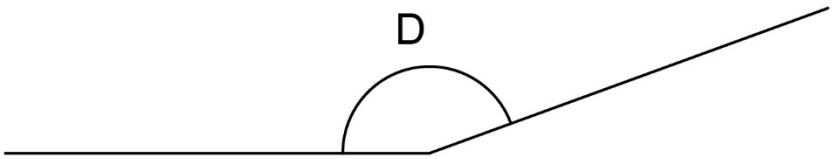

Measure each angle.

Copyright © 2024 Pearson Canada Inc.
The right to reproduce or modify this page is restricted to purchasing schools.
This page may have been modified from its original.

Name_____ Date_____

Geometry
Unit 1 Line Master 2b

What's My Measure? (cont'd)

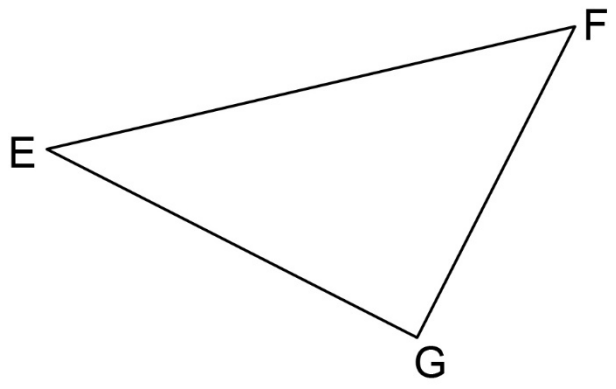

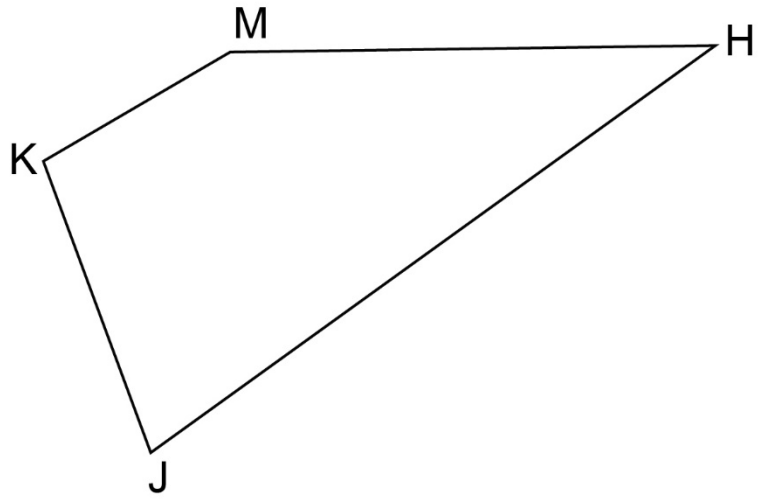

Measure the angles in each shape.

Copyright © 2024 Pearson Canada Inc.
The right to reproduce or modify this page is restricted to purchasing schools.
This page may have been modified from its original.