Name_____ Date_____

Algebra
Unit 2 Line Master 3

How many xihwu (urchins)?

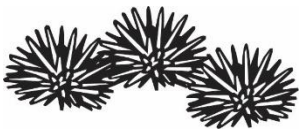

Roll three number cubes.

- Put one number cube in each box to show how many the raven ate, how many are carried each trip, and how many trips there were.
- Use the values to complete the table.
- Write an equation to represent the relation.
- The player with the greater number of xihwu after the given number of trips gets one point.

Equation:	
Number of trips	**Number of xihwu (urchins)**
0	
1	
2	
3	
4	
5	
6	

Raven ate:

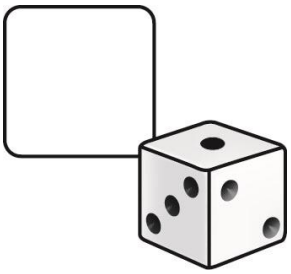

Xihwu (urchins) per trip:

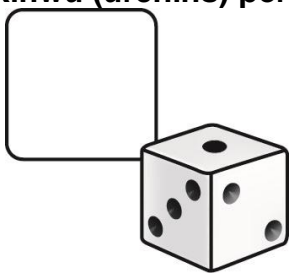

Number of trips:

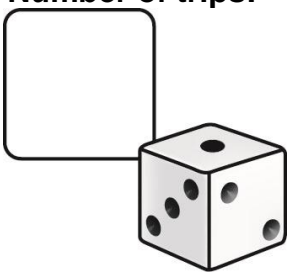

Adapted from Numeracy Explorations through Coast Salish Story by Tannis Reis Calder (sd68)

Copyright © 2025 Pearson Canada Inc.
The right to reproduce or modify this page is restricted to purchasing schools.
This page may have been modified from its original.