Name_____ Date_____

Algebra
Unit 3 Line Master 2i

Answers

1. 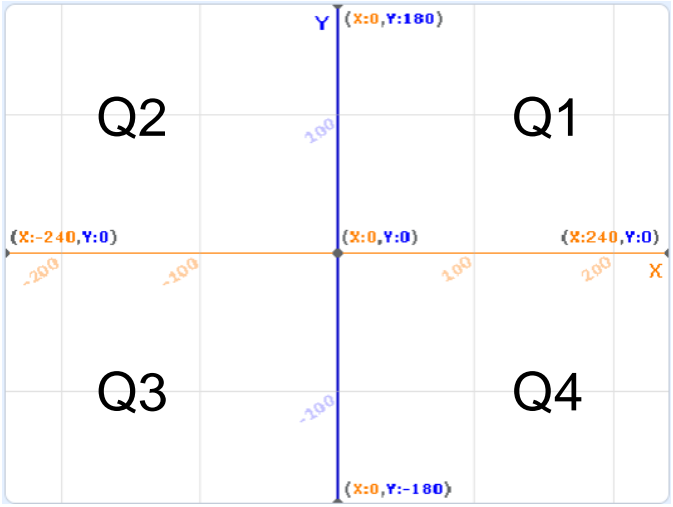

Sample answers:

2. a) I think the turtles will move left because the *x*-coordinates will be negative.
I think they will move up because the *y*-coordinates will be positive.
This means the turtles will be stamped in Quadrant 2.

b)

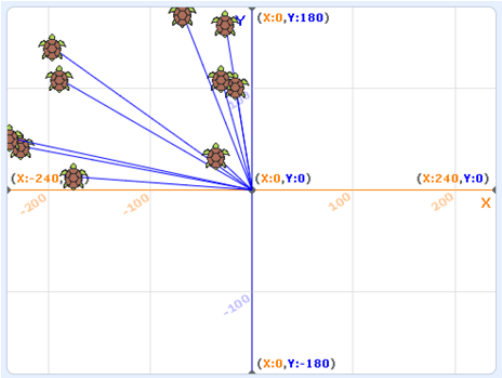

My predictions were correct.
Sample stage output:

3. I left the *y*-coordinate range as 1 to 180.
I changed the *x*-coordinate range to −240 to 240.

Copyright © 2023 Pearson Canada Inc.
The right to reproduce or modify this page is restricted to purchasing schools.
This page may have been modified from its original.

Name_____ Date_____

Algebra
Unit 3 Line Master 2j

Answers (cont'd)

4. a) I think the turtles will move right because the *x*-coordinates will be positive.
   I think they will move down because the *y*-coordinates will be negative.
   This means the turtles will be stamped in Quadrant 4.
   b)

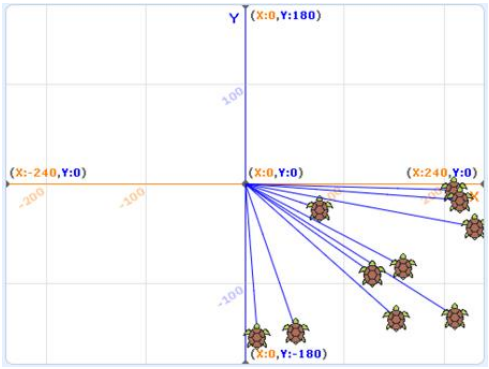

My predictions were correct.
   Sample stage output:

5. I left the *x*-coordinate range as 1 to 240.
   I changed the *y*-coordinate range to −180 to 180.

6. a) I think the turtles will move left because the *x*-coordinates will be negative.
   I think they will move down because the *y*-coordinates will be negative.
   This means the turtles will be stamped in Quadrant 3.
   b)

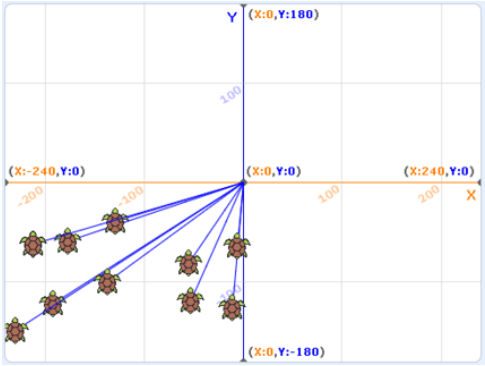

My predictions were correct.
   Sample stage output:

7. I set the *x*-coordinate range to −240 to 240 and the *y*-coordinate range to −180 to 180.

Copyright © 2023 Pearson Canada Inc.
The right to reproduce or modify this page is restricted to purchasing schools.
This page may have been modified from its original.