Name_____ Date_____

Measurement
Unit 1 Line Master 6a

Which Nets Make a Cube?

1.

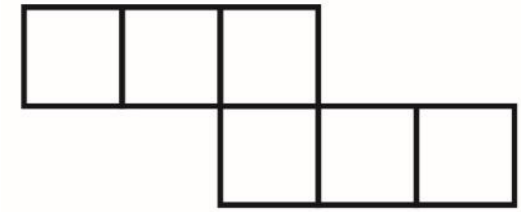

2.

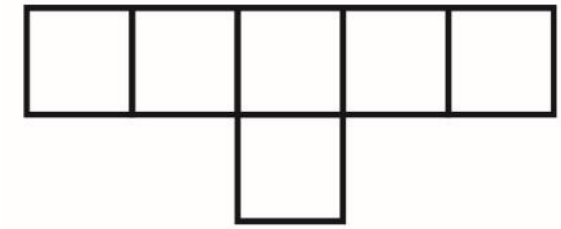

3.

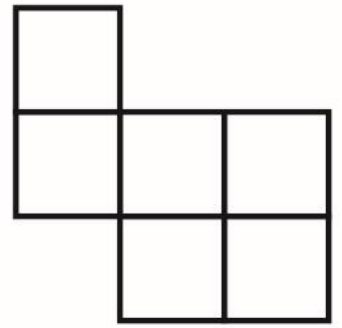

4.

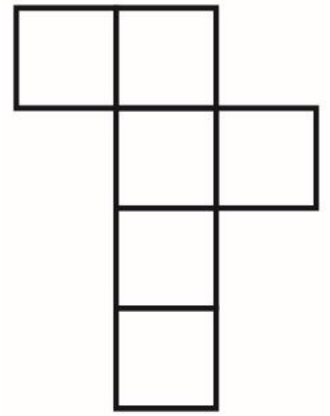

5.

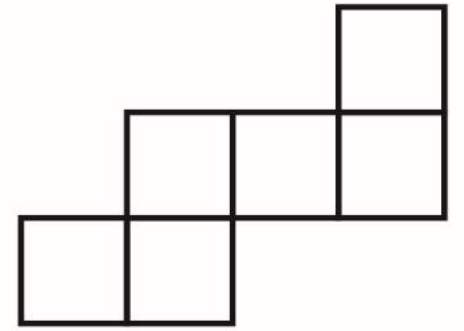

6.

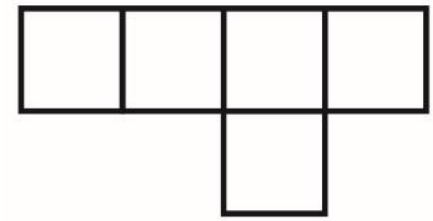

Copyright © 2023 Pearson Canada Inc.

The right to reproduce or modify this page is restricted to purchasing schools.
This page may have been modified from its original.

Name_____ Date_____

Measurement
Unit 1 Line Master 6b

Which Nets Make a Cube? (cont'd)

7.

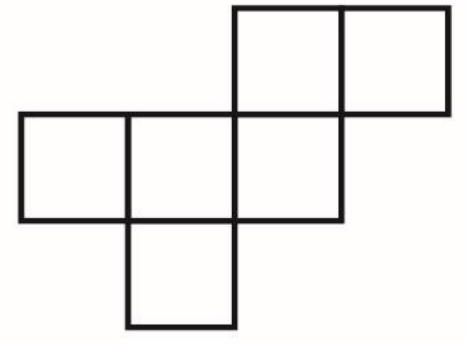

8.

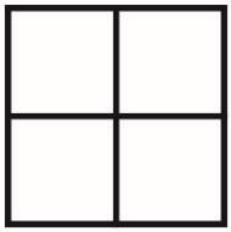

9.

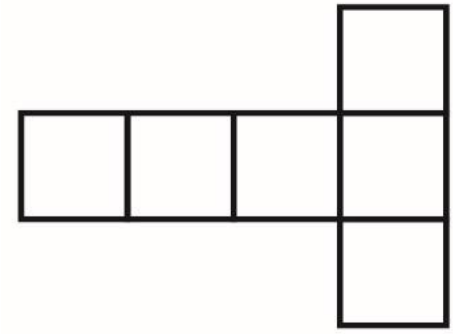

10.

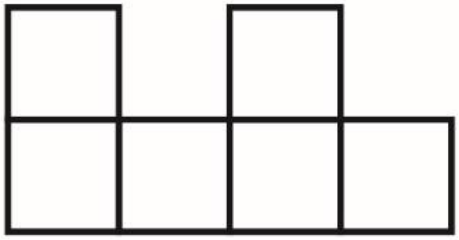

11.

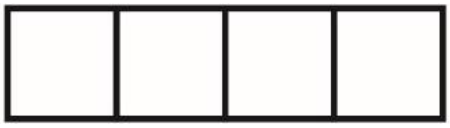

12.

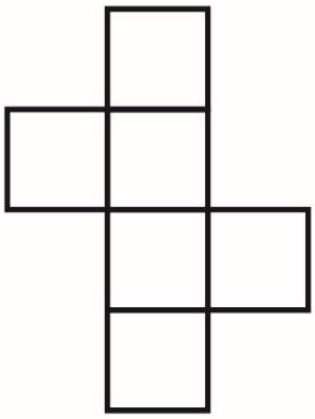

Copyright © 2023 Pearson Canada Inc.

The right to reproduce or modify this page is restricted to purchasing schools.
This page may have been modified from its original.

Name_____ Date_____

Measurement
Unit 1 Line Master 6c

Which Nets Make a Cube? (cont'd)

13.

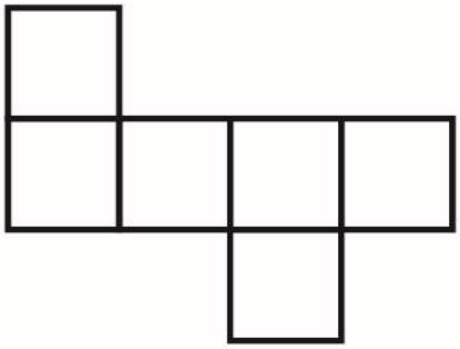

14.

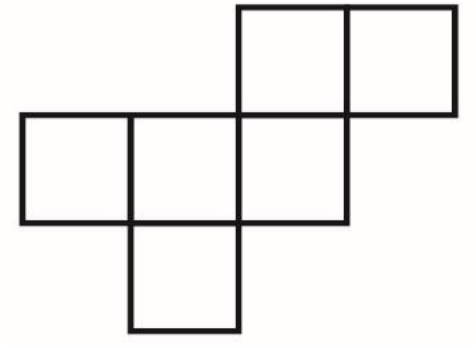

15.

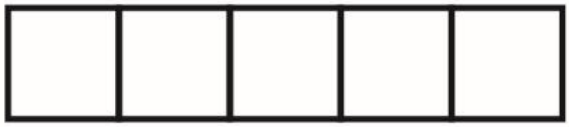

16.

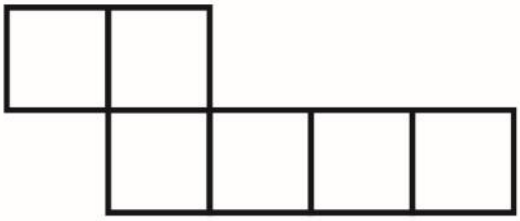

17.

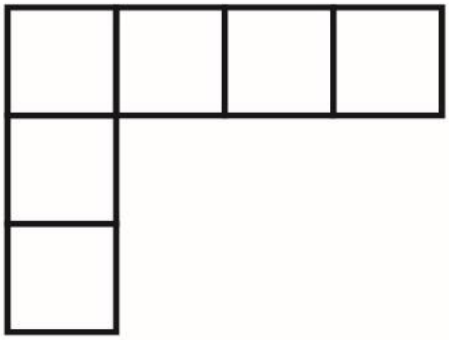

18.

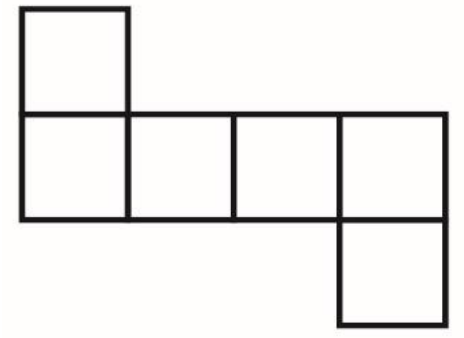

Copyright © 2023 Pearson Canada Inc.

The right to reproduce or modify this page is restricted to purchasing schools.
This page may have been modified from its original.

Name_____ Date_____

Measurement
Unit 1 Line Master 6d

Which Nets Make a Cube? (cont'd)

19.

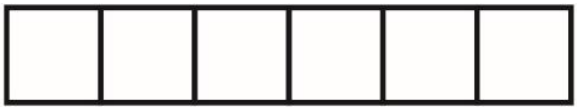

20.

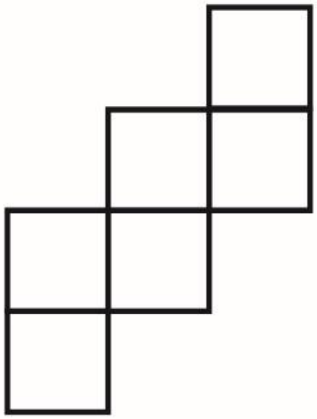

21.

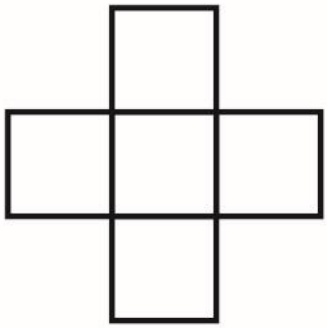

22.

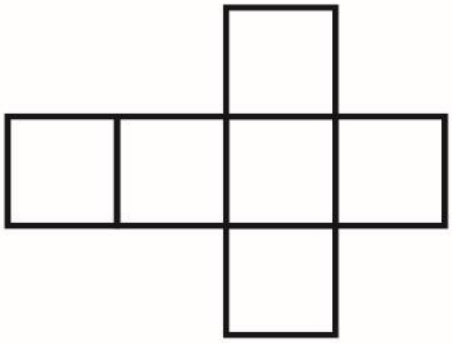

23.

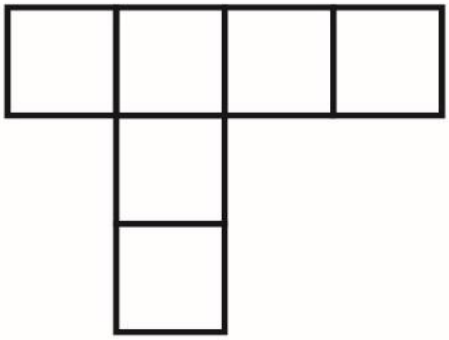

24.

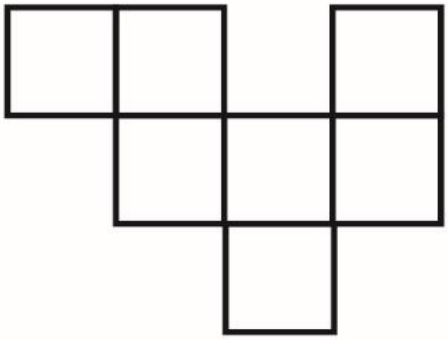

Copyright © 2023 Pearson Canada Inc.

The right to reproduce or modify this page is restricted to purchasing schools.
This page may have been modified from its original.