Name_____ Date_____

Number
Unit 3 Line Master 3a

Match Up!
Graphs

Graph P

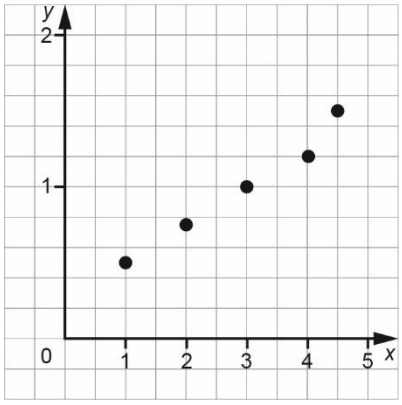

Graph Q

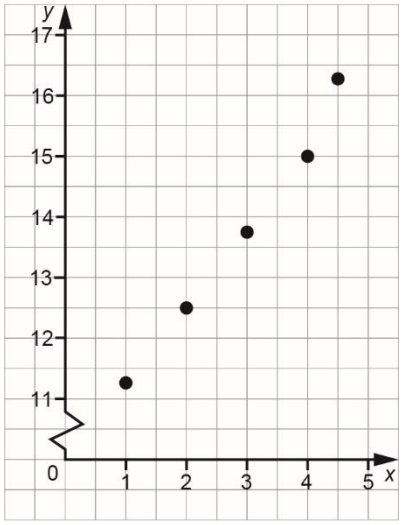

Graph R

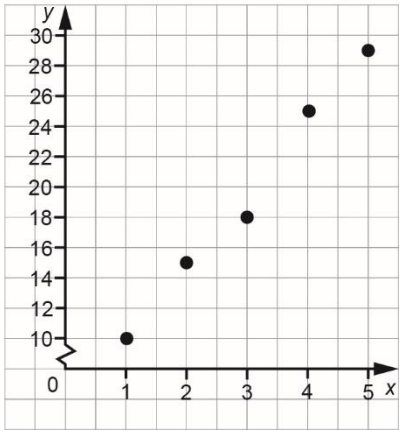

Graph S

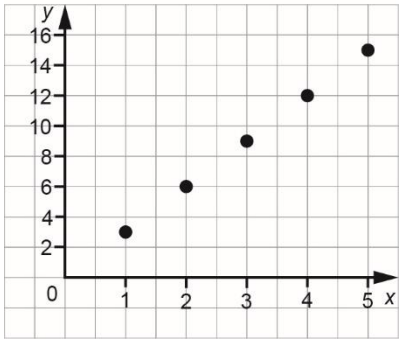

Copyright © 2023 Pearson Canada Inc.
The right to reproduce or modify this page is restricted to purchasing schools.
This page may have been modified from its original.

Name_____ Date_____

Number
Unit 3 Line Master 3b

Match Up! (cont'd)

Graphs

Graph T

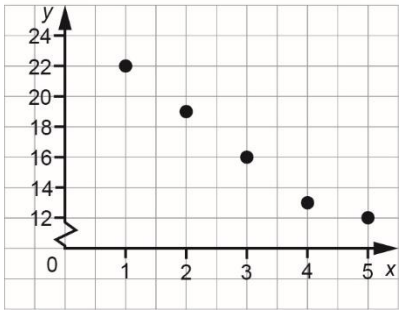

Copyright © 2023 Pearson Canada Inc.
The right to reproduce or modify this page is restricted to purchasing schools.
This page may have been modified from its original.