Number

Activity 11 Assessment
Dividing Fractions

Dividing Fractions

Divides a whole number by a fraction or vice versa	Divides a fraction by another fraction, without needing to partition a 'left-over' portion	Divides a fraction by another fraction, with partitioning of a 'left-over' portion	Represents and solves problems that involve fraction division
$\frac{3}{4} \div 3$ "I know that $\frac{3}{4}$ is made up of 3 one-fourth pieces. So, when I divide by 3, I get $\frac{1}{4}$. 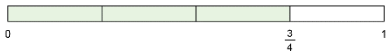 $\frac{3}{4} \div 3 = \frac{1}{4}$	$\frac{3}{2} \div \frac{3}{4}$ "I want to know how many three-fourths are in 3 halves. I can start by drawing a number line, partitioning it in fourths, marking $\frac{3}{2}$ and making hops of $\frac{3}{4}$ until I get there. 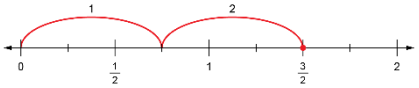 It takes 2 hops, so $\frac{3}{2} \div \frac{3}{4} = 2$."	$\frac{2}{3} \div \frac{1}{2}$ "I drew a number line from 0 to 1 and marked $\frac{2}{3}$ on it. I also added markings for sixths because I know that $\frac{1}{2}$ is the same as $\frac{3}{6}$ and $\frac{2}{3}$ is the same as $\frac{4}{6}$. I made hops that were $\frac{1}{2}$ unit long. 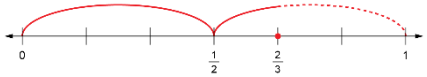 From my model, I can see that it takes $1\frac{1}{3}$ hops to get to $\frac{2}{3}$, so $\frac{2}{3} \div \frac{1}{2} = 1\frac{1}{3}$."	Maya has $2\frac{1}{4}$ cups (c) of sugar. Their iced tea recipe uses $\frac{3}{4}$ c of sugar to make a pitcher of tea. How many pitchers of tea can Maya make with the sugar they have? "I drew a rectangle to represent the sugar. I partitioned it to show fourths. Then I marked off in three-fourths to find out how many pitchers of tea Maya can make. 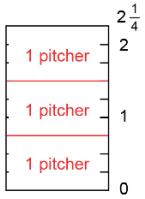 From my drawing, Maya can make 3 pitchers of iced tea."

Copyright © 2023 Pearson Canada Inc.
The right to reproduce or modify this page is restricted to purchasing schools.
This page may have been modified from its original.

Activity 11 Assessment

Dividing Fractions

Observations/Documentation			

Copyright © 2023 Pearson Canada Inc.

The right to reproduce or modify this page is restricted to purchasing schools.
This page may have been modified from its original.