Name_____ Date_____

Measurement
Unit 1 Line Master 5a

# Explore the Area of Triangles

1. Use a geoboard to create different rectangles and triangles with the same base and height as the rectangle. Complete the chart.

| Rectangle Measurements (units) | Rectangle Area (square units) | Triangle Measurements (units) | Triangle Area (square units) |
|---|---|---|---|
| 2 by 1 | 2 | 2 by 1 | 1 |
| | | | |
| | | | |
| | | | |
| | | | |

How does the area of a triangle relate to the area of a rectangle with the same base and height?

2. a) Cut out the triangles for each rectangle and explore the relationship you discovered in question 1 between the area of rectangles and triangles. Does it work for all triangles? In some examples you may need to cut the triangle at the vertex perpendicular to the base.

**Rectangle 1**

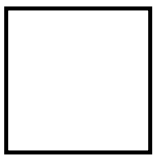

**Rectangle 2**

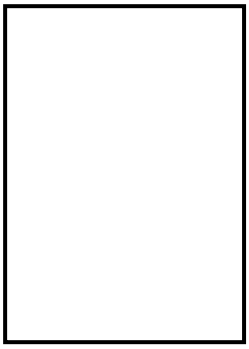

**Rectangle 3**

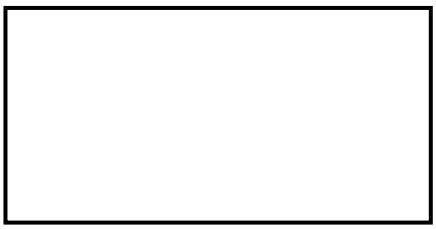


Copyright © 2023 Pearson Canada Inc.
The right to reproduce or modify this page is restricted to purchasing schools.
This page may have been modified from its original.

Name_____ Date_____

Measurement
Unit 1 Line Master 5b

# Explore the Area of Triangles (cont'd)

**Triangles 1**

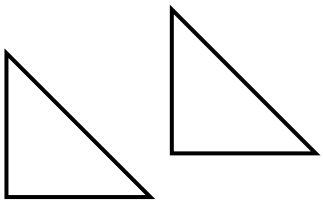

**Triangles 2**

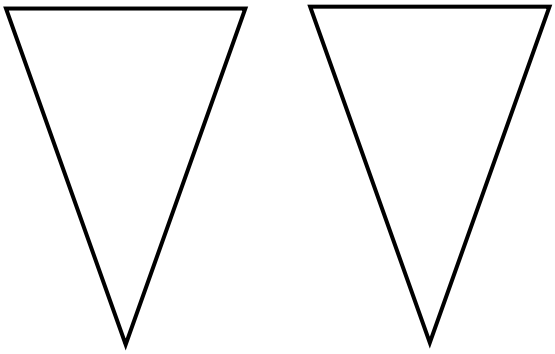

**Triangles 3**

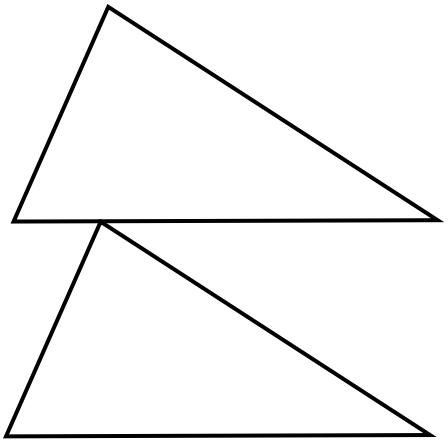

b) Make your own rectangle and triangles pair on grid paper. Trade with a partner.


Copyright © 2023 Pearson Canada Inc.

The right to reproduce or modify this page is restricted to purchasing schools.
This page may have been modified from its original.