Activity 5 Assessment

Sorting in Venn Diagrams and Carroll Diagrams

Sorting in Venn and Carroll Diagrams

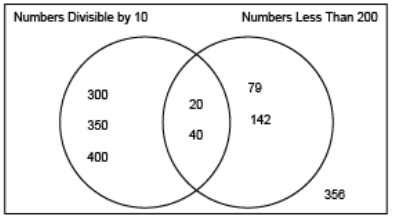

Identifies and describes a sorting rule for numbers shown in a Venn diagram.

"The numbers in the left loop are divisible by 10 and the numbers in the right loop are less than 200. The numbers 20 and 40 are in the intersection of the loops because they fit both sorting rules."

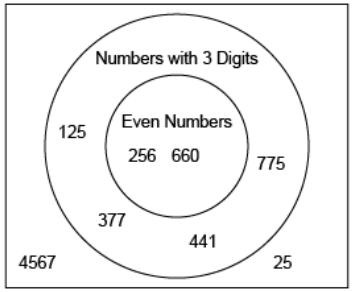

Creates a Venn diagram to represent and describe number pattern relationships.

"I created this Venn diagram to represent the pattern relationships. The outer circle has 3-digit numbers and the inner circle has 3-digit numbers that are even. The outer numbers are not 3-digit numbers."

Completes a Carroll diagram to solve a problem about number pattern relationships.

Where would you put 135, 304, 14, 512, 21, 28 in the Carroll diagram?

	Digits add up to 8 or less	Digits do not add to 8 or less
2 digits	62, 70, 51, 14, 21	72, 88, 54, 28
Not 2 digits	123, 206, 421, 304, 512	248, 372, 567, 135

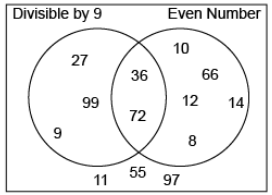

Fluently and flexibly identifies, describes, and solves a problem using charts or diagrams.

	Odd numbers	Not odd numbers
Divisible by 3	27, 99, 9	36, 66, 72, 12
Not divisible by 3	55, 97, 11	8, 14, 10

"I used the same numbers but sorted them differently to identify and describe different pattern relationships."

Observations/Documentation

Copyright © 2022 Pearson Canada Inc.
The right to reproduce or modify this page is restricted to purchasing schools.
This page may have been modified from its original.