Name_____ Date _____

Master 33a

Our Structure

Stations 1 and 2

We built _____

Circle the solids you used.

Solid	Number Used	Shapes of Faces You See on Structure
Prisms 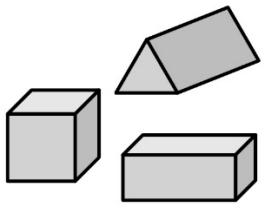		
Cone 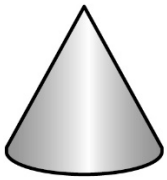		
Cylinder 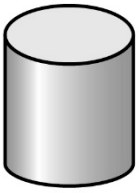		
Sphere 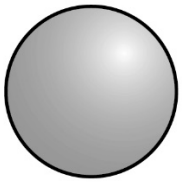		

Copyright © 2023 Pearson Canada Inc.
The right to reproduce or modify this page is restricted to purchasing schools.
This page may have been modified from its original.

Name_____ Date _____

Master 33b

Our Structure

Station 3

We built _____

Solid	Number of Linking Cubes Used	Shapes of Faces You See
Prisms 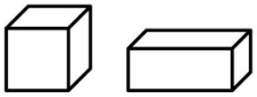		

Copyright © 2023 Pearson Canada Inc.
The right to reproduce or modify this page is restricted to purchasing schools.
This page may have been modified from its original.