Activity 11 Assessment

Grids and Transformations Consolidation

Locating and Plotting Points in First Quadrant of Cartesian Plane			
Uses coordinates to describe the location of points on a grid. 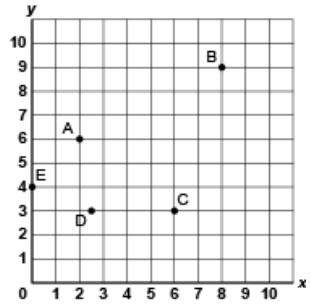 "The coordinates of Point A are (2, 6)."	Plots and identifies points with decimal coordinates on a grid with various scales. 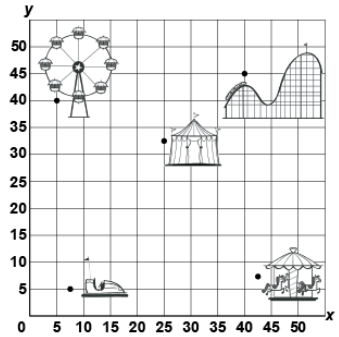 "The bumper cars are at (7.5, 5)."	Translates a point and identifies coordinates of its image. 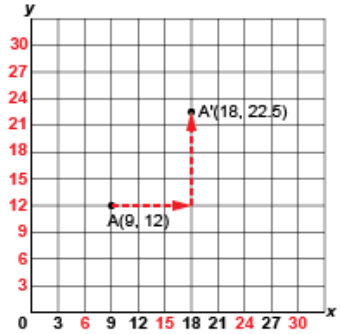 "I translated Point A right 9 units and up 10.5 units to A'(18, 22.5)."	Flexibly predicts the location and coordinates of a point after a translation. 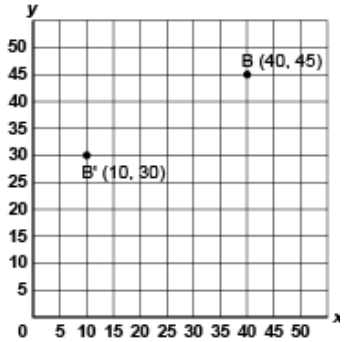 "The translation was left 30 units and down 15 units. So, I subtracted 30 from the *x*-coordinate and 15 from the *y*-coordinate: (40 – 30, 45 – 15) → B'(10, 30)."
Observations/Documentation			

Copyright © 2022 Pearson Canada Inc.
The right to reproduce or modify this page is restricted to purchasing schools.
This page may have been modified from its original.

Activity 11 Assessment

Grids and Transformations Consolidation

Applying and Visualizing Translations and Reflections			
Identifies translations and reflections of 2-D shapes on a grid. 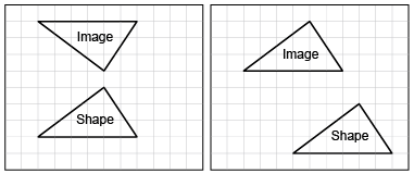 "The first image shows a reflection and the second image shows a translation."	Identifies the translation/reflection used to move a shape and line of reflection. 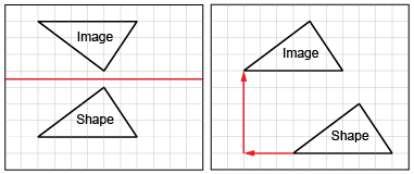 "The first shape was reflected in a horizontal line midway between the shape and its image. The second shape was translated left 3 squares and up 5 squares."	Describes and performs translations and reflections on a grid using labelled vertices. 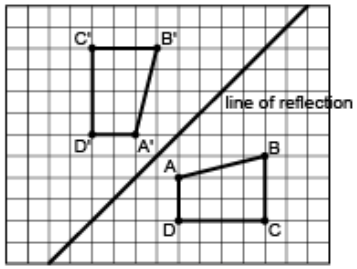 "I labelled matching vertices with the same letter. The vertices of the image have prime symbols."	Visualizes and predicts where image of a shape will be after a translation/reflection. 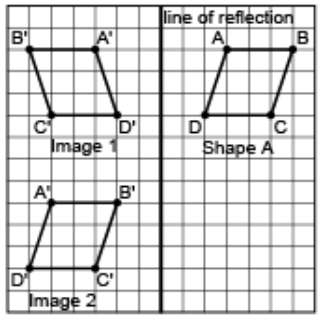 "I can picture Shape A's reflection Image 1 on the other side of the line, with matching vertices the same distance from the line of reflection. I can picture moving Shape A left 8 squares and down 7 squares to Image 2."
Observations/Documentation			

Copyright © 2022 Pearson Canada Inc.
The right to reproduce or modify this page is restricted to purchasing schools.
This page may have been modified from its original.